LADOS DEL POLIGONO

Observa:

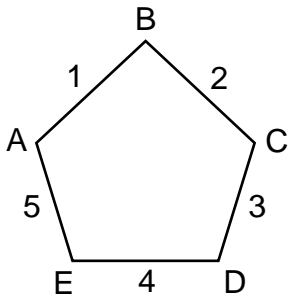

Fijémonos en el polígono:

- Tiene ..... lados.
- Tiene ..... vértices.

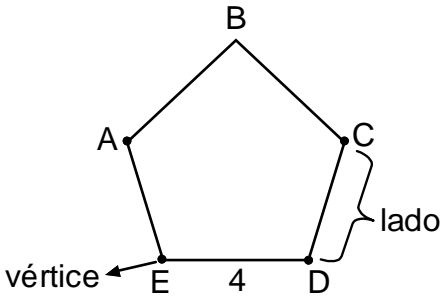

Aprendemos las partes del polígono:

Ahora practicamos:

1.

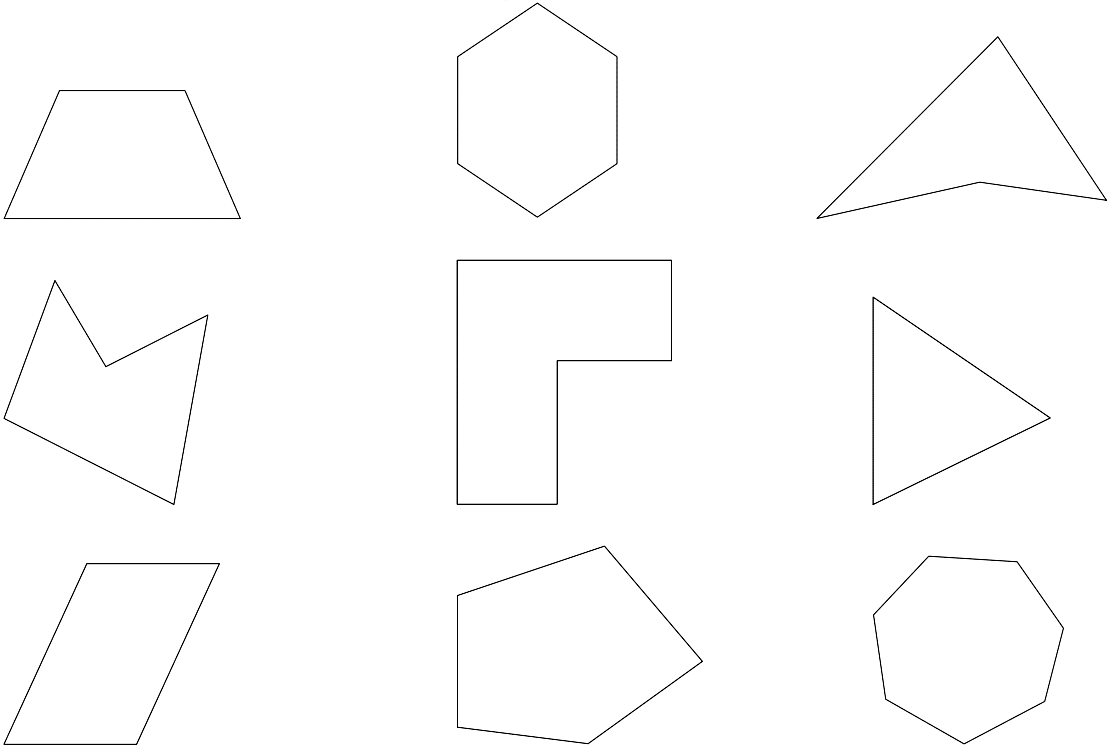

Repasa con color los lados del polígono y colorea un ○ en cada vértice.

2.

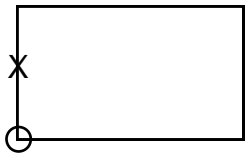

¿Cuántos lados y vértices hay? Cuenta colocando X cada lado y un ○ en cada vértice.

..... lados
..... vértice

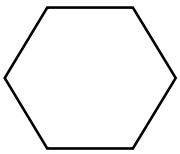

..... lados
..... vértices

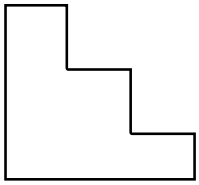

..... lados
..... vértices

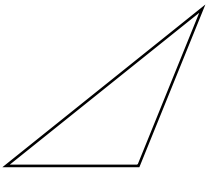

..... lados
..... vértices

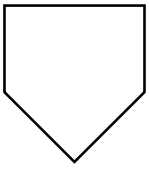

..... lados
..... vértices

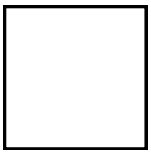

..... lados
..... vértices

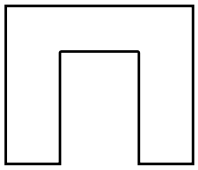

..... lados
..... vértices

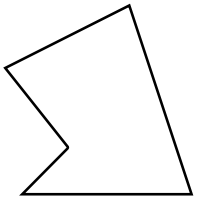

..... lados
..... vértices

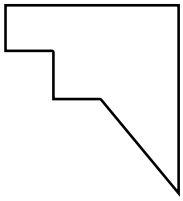

..... lados
..... vértices

3.

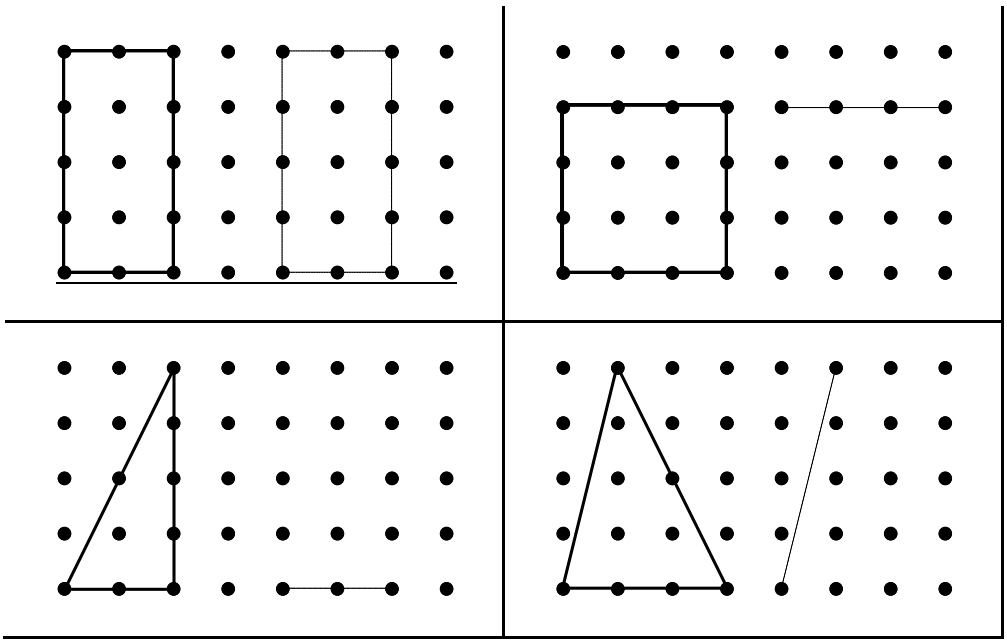

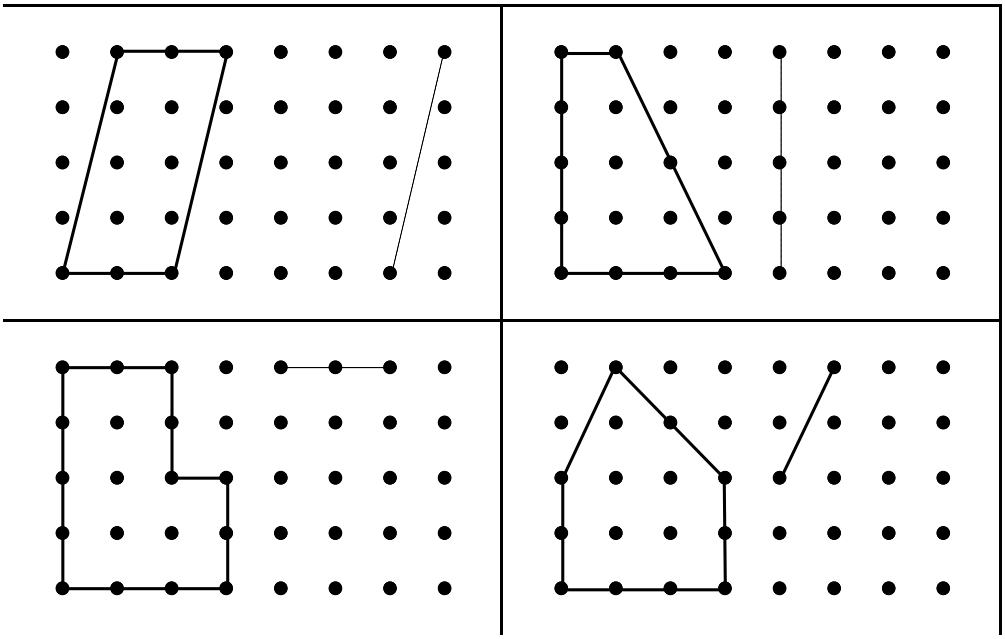

Copia cada polígono:

4. Ahora dibuja:

Polígono de 4 lados	Polígono de 6 lados
Polígono de 5 lados	Polígono de 3 lados
Polígono de 6 vértices	Polígono de 4 vértices
Polígono de 5 vértices	Polígono de 3 vértices